ESCOLA: _____

NOME: _____

PROFESSOR: _____ DATA: ___/___/_____

ADIÇÃO

1 -

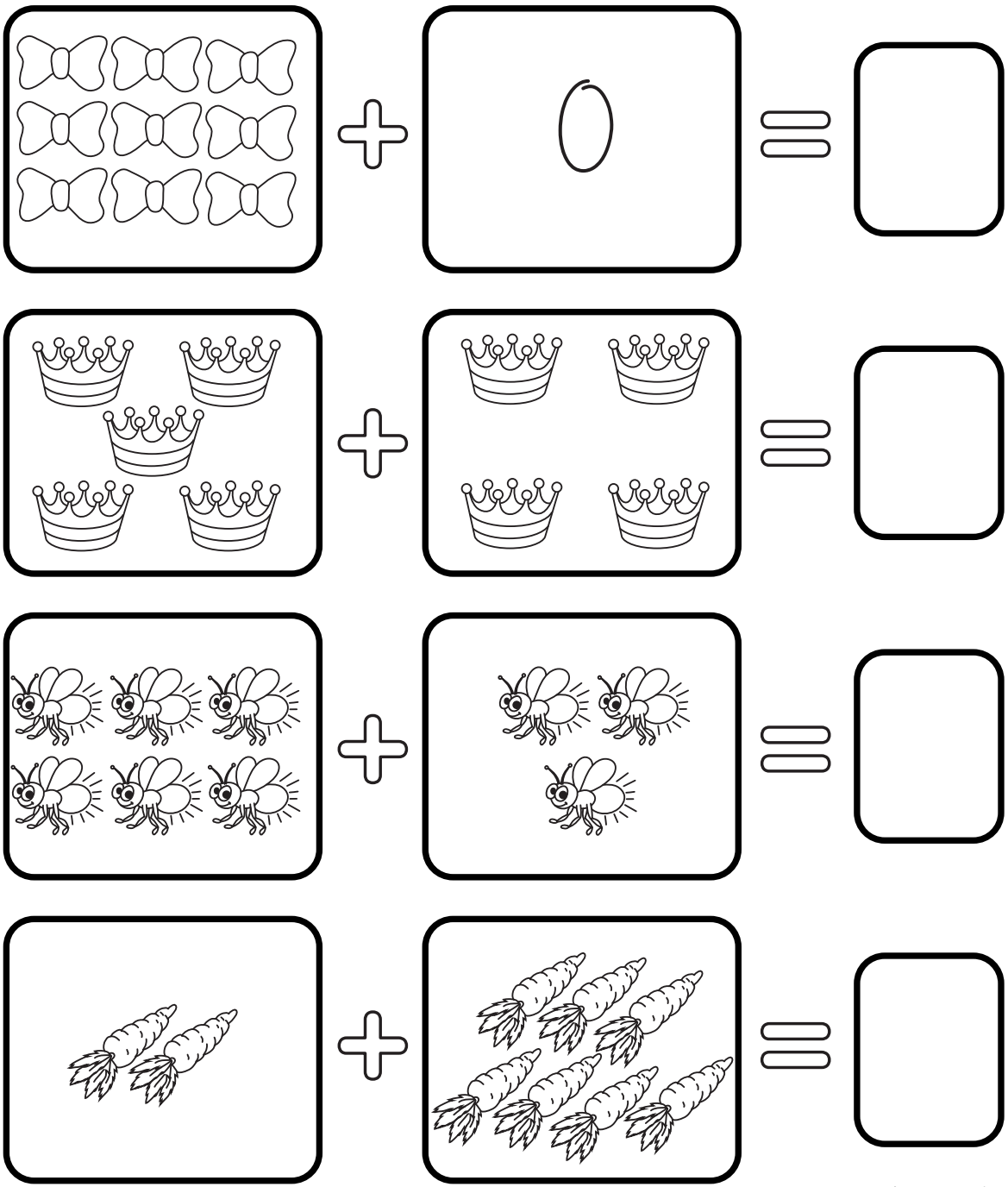

A ADIÇÃO É UMA OPERAÇÃO QUE PERMITE ACRESCENTAR UMA QUANTIDADE A OUTRA. RESOLVA AS OPERAÇÕES ABAIXO